Name_____

# Angles and Their Measures

Date_____ Period____

**Find the measure of each angle to the nearest degree.**

1)

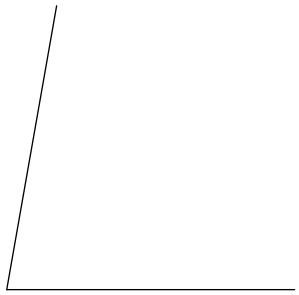

2)

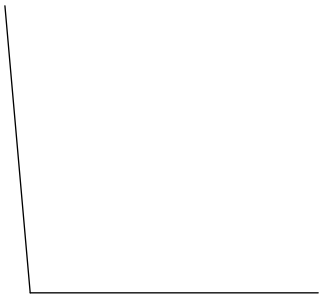

3)

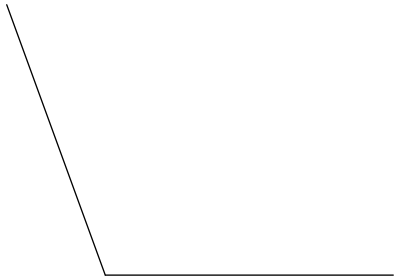

4)

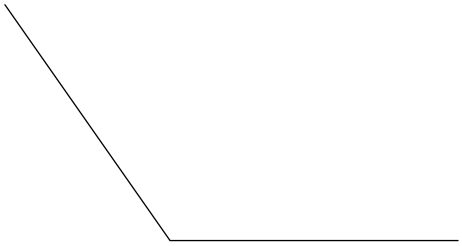

5)

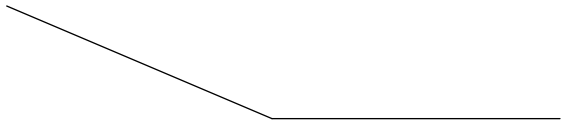

6)

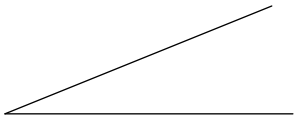

7)

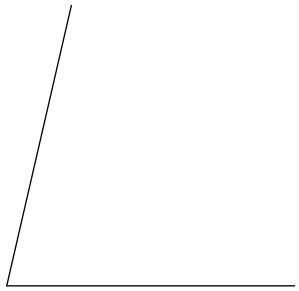

8)

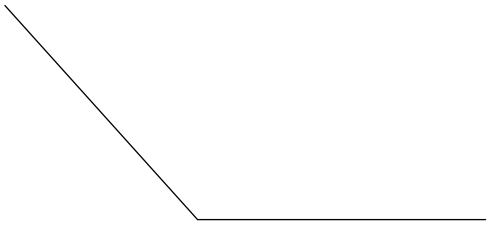

9)

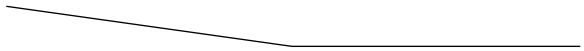

10)

**Draw an angle with the given measurement.**

11) 90°

12) 70°

13) 120°

14) 105°

15) 31°

16) 166°

17) 144°

18) 53°

Name_____

# Angles and Their Measures

Date_____ Period____

**Find the measure of each angle to the nearest degree.**

1)

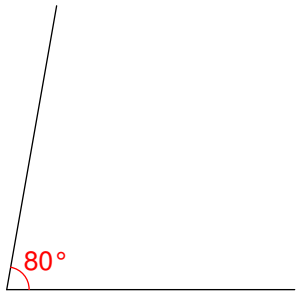


2)

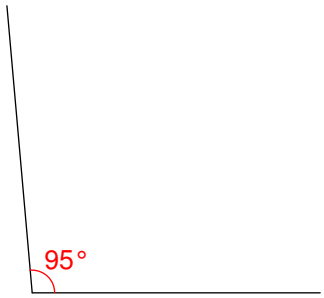


3)

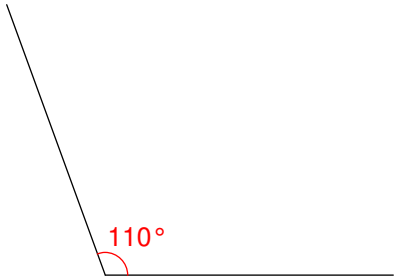


4)

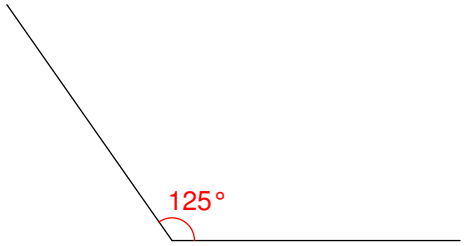


5)

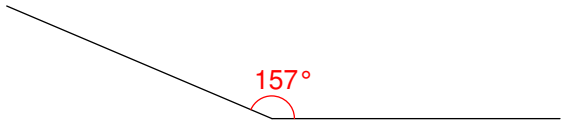


6)

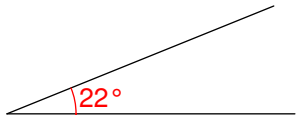


7)

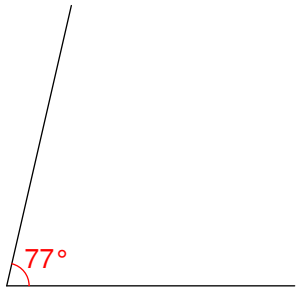


8)

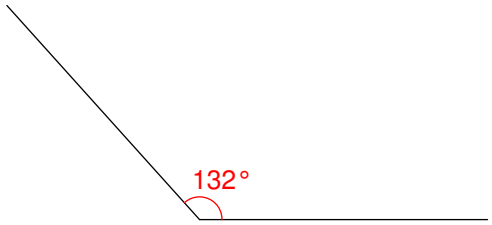


9)

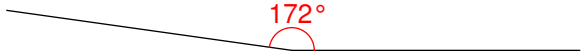


10)

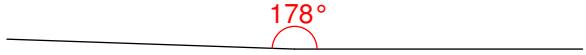

**Draw an angle with the given measurement.**

11) 90°

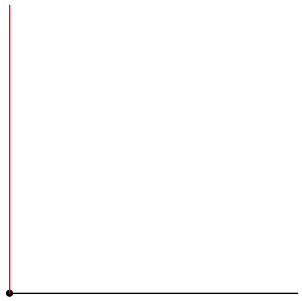

12) 70°

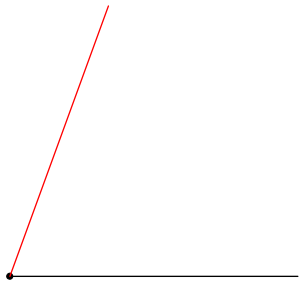

13)

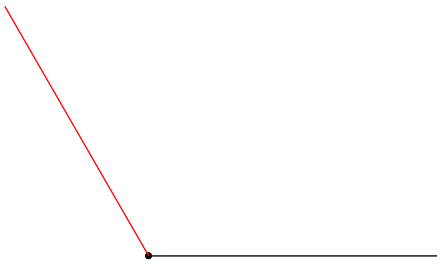

120°

14)

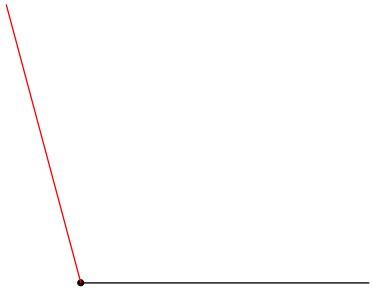

105°

15) 31°

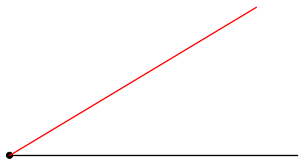

16)

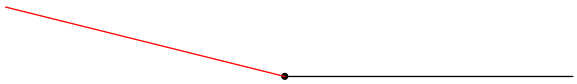

166°

17)

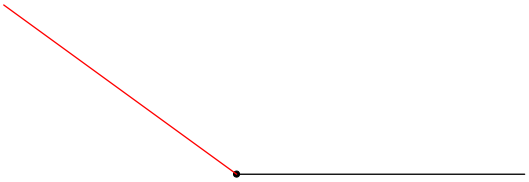

144°

18) 53°

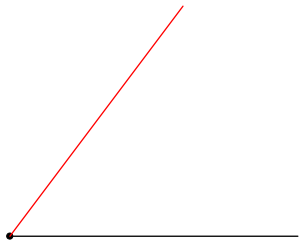